Name _____ Date _____ Period _____

DIRECTIONS: Place your answers in the given blanks. Show work. Remember to label your answers with correct units of measure when necessary! Leave answers in exact terms (using radicals, if necessary).

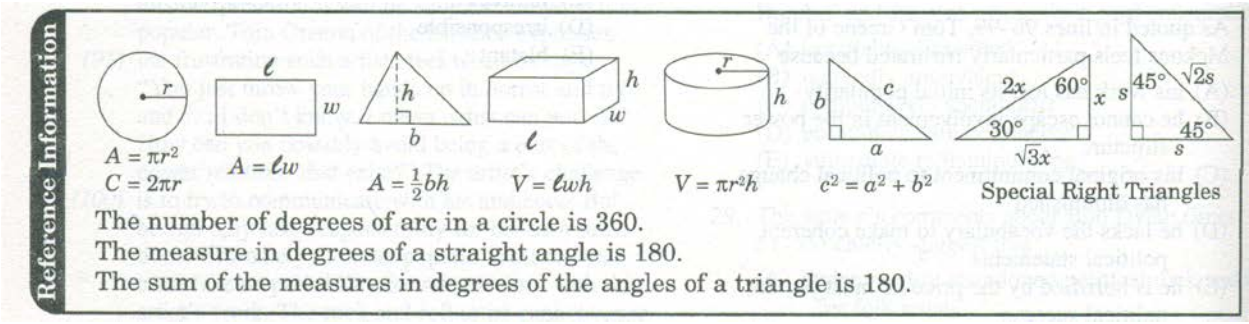

1.

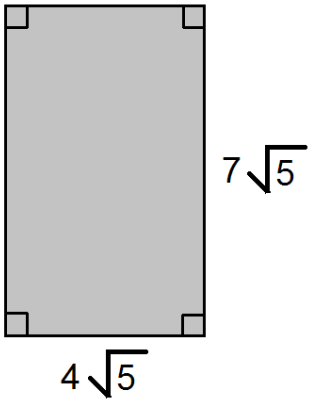

What is the area of the shaded region of the diagram? _____

2.

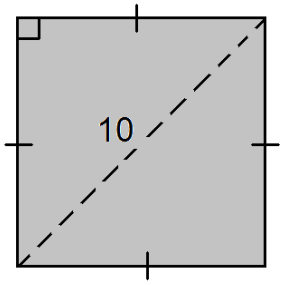

What is the area of the shaded region of the diagram? _____

3.

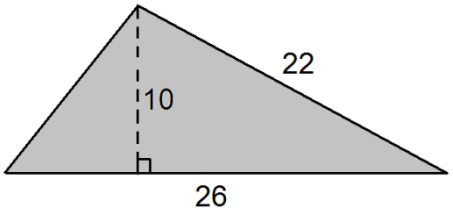

What is the area of the shaded region of the diagram? _____

4.

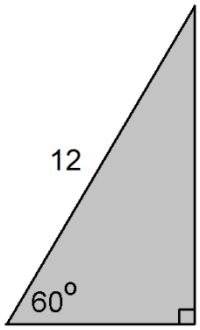

What is the area of the shaded region of the diagram? _____

5.

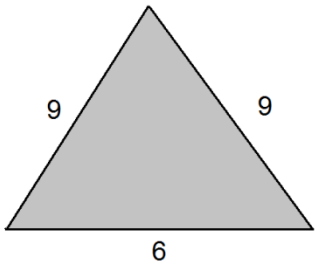

What is the area of the shaded region of the diagram? _____

6.

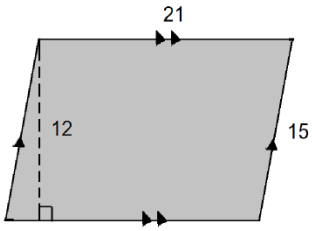

What is the area of the shaded region of the diagram? _____

7.

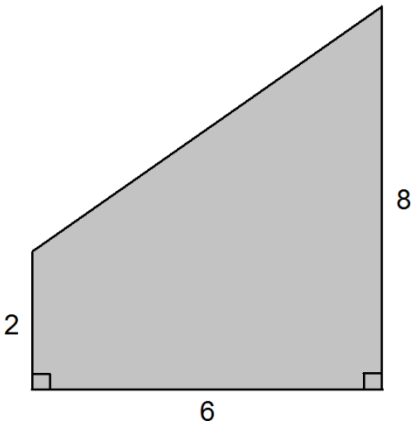

What is the area of the shaded region of the diagram? _____

8.

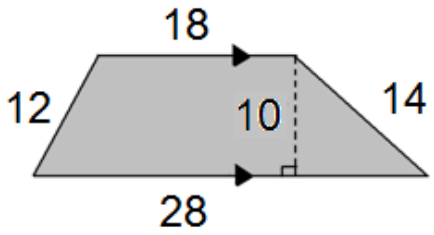

What is the area of the shaded region of the diagram? _____

9. What is x ? _____

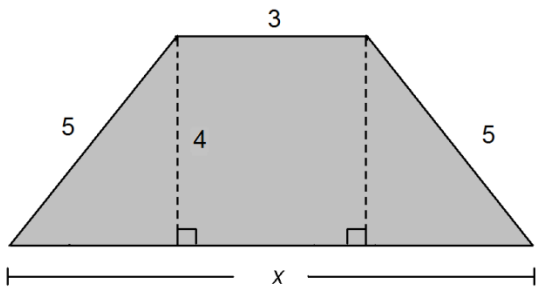

What is the area of the shaded region of the diagram? _____

10.

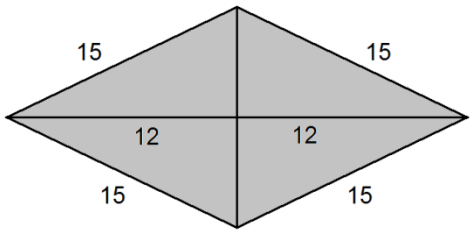

What is the area of the shaded region of the diagram? _____

11.

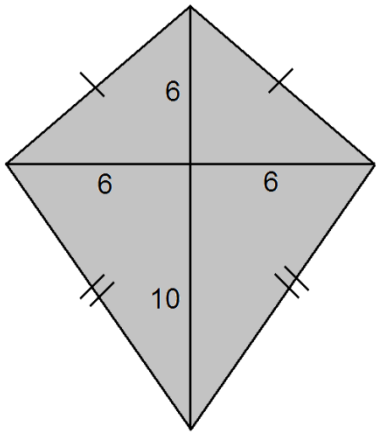

What is the area of the shaded region of the diagram? _____

12.

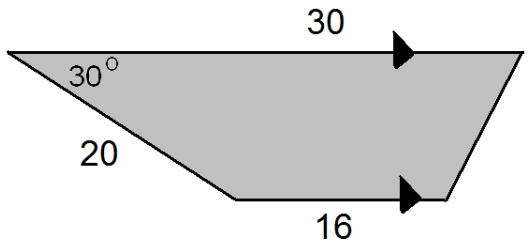

What is the area of the shaded region of the diagram? _____

13.

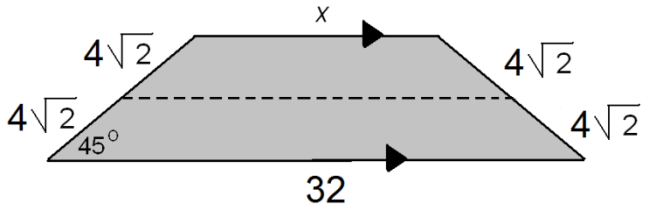

What is the median? _____

What is the height? _____

What is x ? _____

What is the area of the shaded region of the diagram? _____

14.

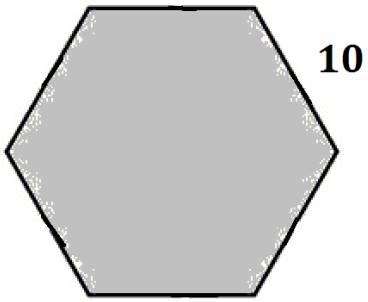

The following diagram is a regular hexagon with a side of 10.

What is the radius? _____

What is the apothem? _____

What is the area of the shaded region of the diagram? _____

15.

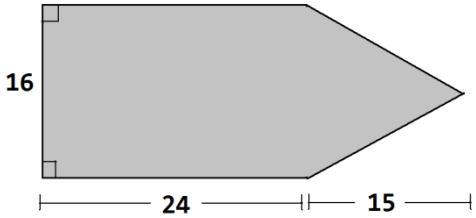

Find the area of the shaded region of the diagram. _____

16.

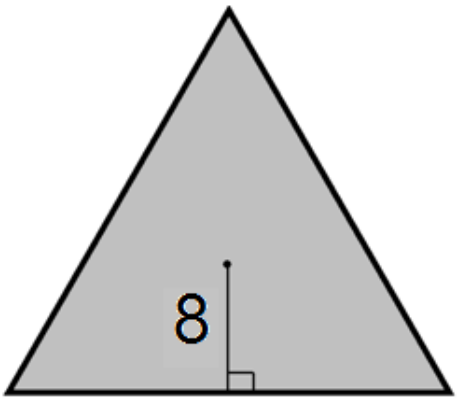

The following diagram is an equilateral triangle with apothem of 8.

What is the radius? _____

What is the area of the shaded region of the diagram? _____

17.

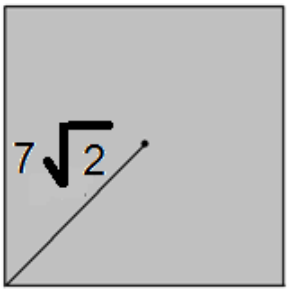

The following diagram is square with radius of $7\sqrt{2}$.

What is the apothem? _____

What is the area of the shaded region of the diagram? _____

18.

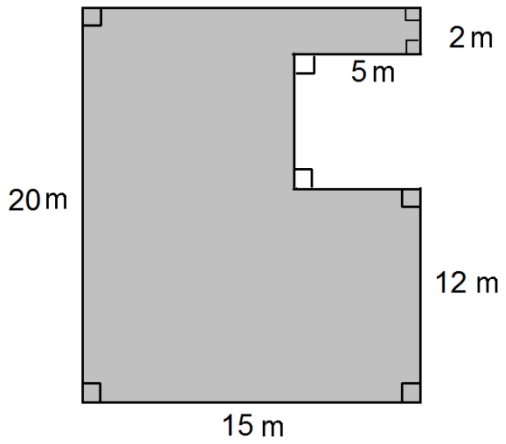

Shantil's driveway is shown in the following diagram. She is going to pay $21 per square meter to have the driveway covered in asphalt. How much will Shantil have to pay for the asphalt?

_____

19.

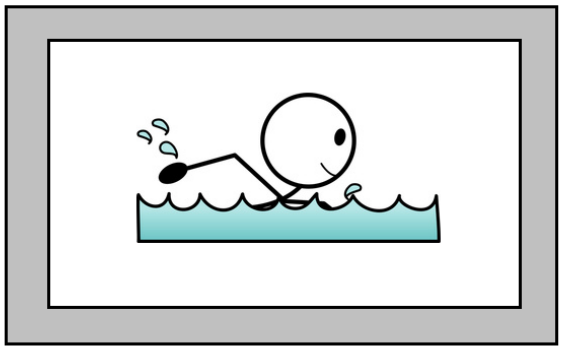

A 30 ft x 18 ft swimming pool is surrounded by a 2 ft wide concrete sidewalk. What is the area of the sidewalk?

_____

20. The length of a rectangle is 3 cm less than three times the width. The perimeter of the rectangle is 106 cm. What is the area of the rectangle?

_____